Phase One – 10 Question Quiz

1)

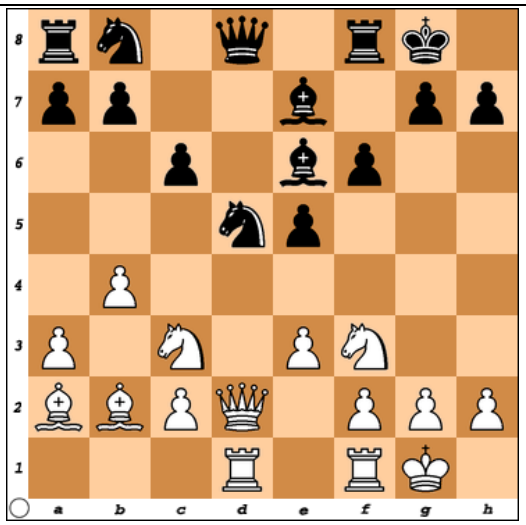

How many of Whites pieces are attacking the Black Knight on d5? _____

2) How many of Blacks pieces and pawns are defending the Black Knight? _____

3) Would it be profitable for White to capture the Black Knight? _____

4) How many different ways can White possibly checkmate Black? _____

5)

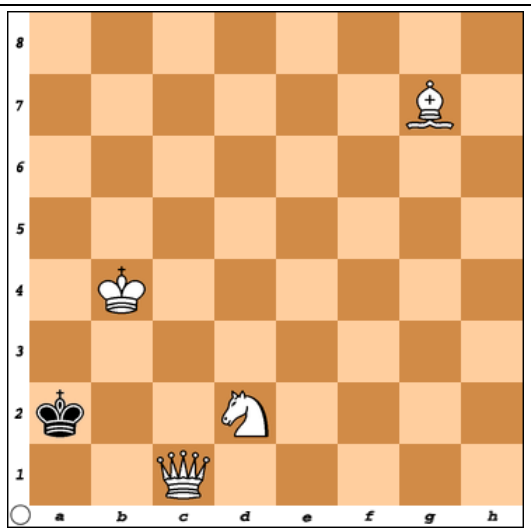

Write each answer below using chess notation.

Whites move

Mating Patterns. Name the mate

6) _____

7) _____

8) _____

6)

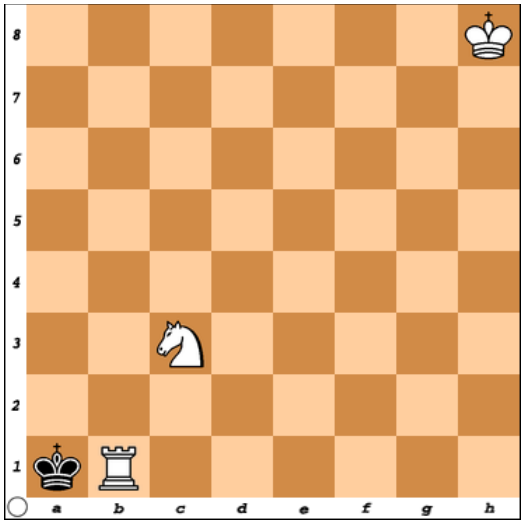

7)

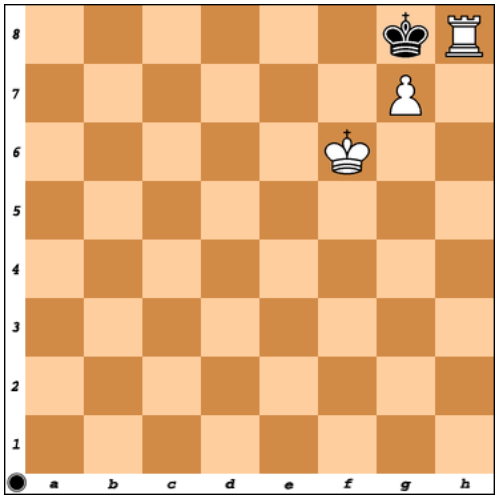

8)

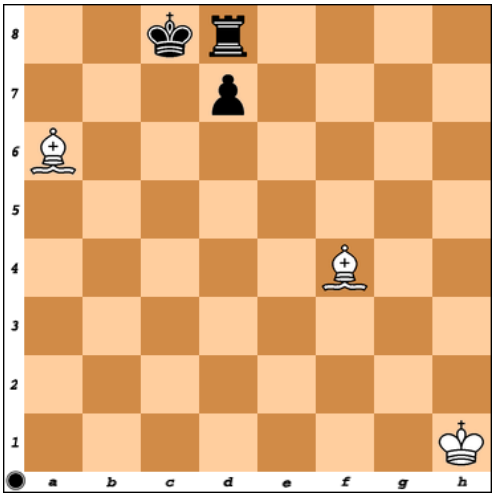

9)

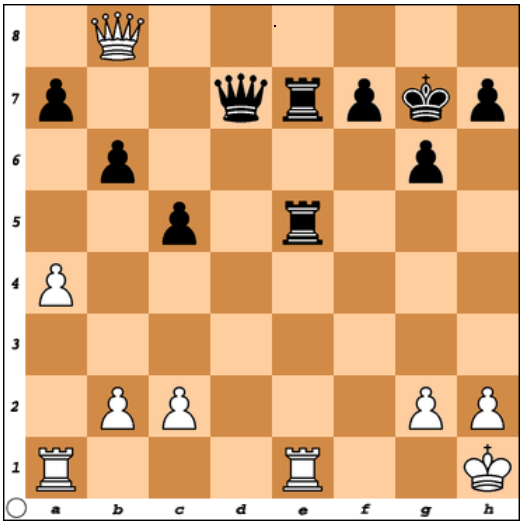

Find the twofold attack

_____

Profit= _____

Whites move

10)

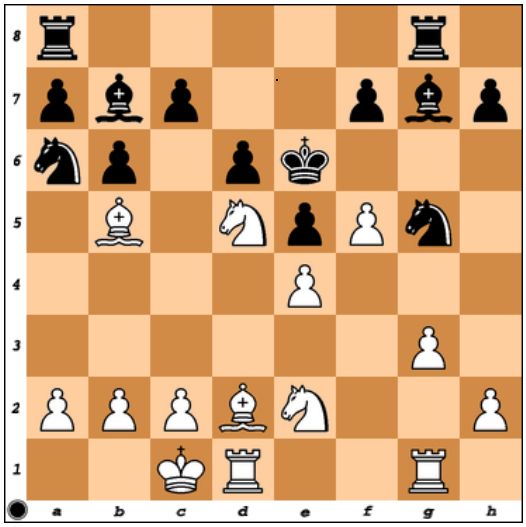

Blacks move; Circle: A, B, C, or D

A) Check
B) Checkmate
C) Stalemate
D) None of the Above